One Two

Series D

PASSING TIME

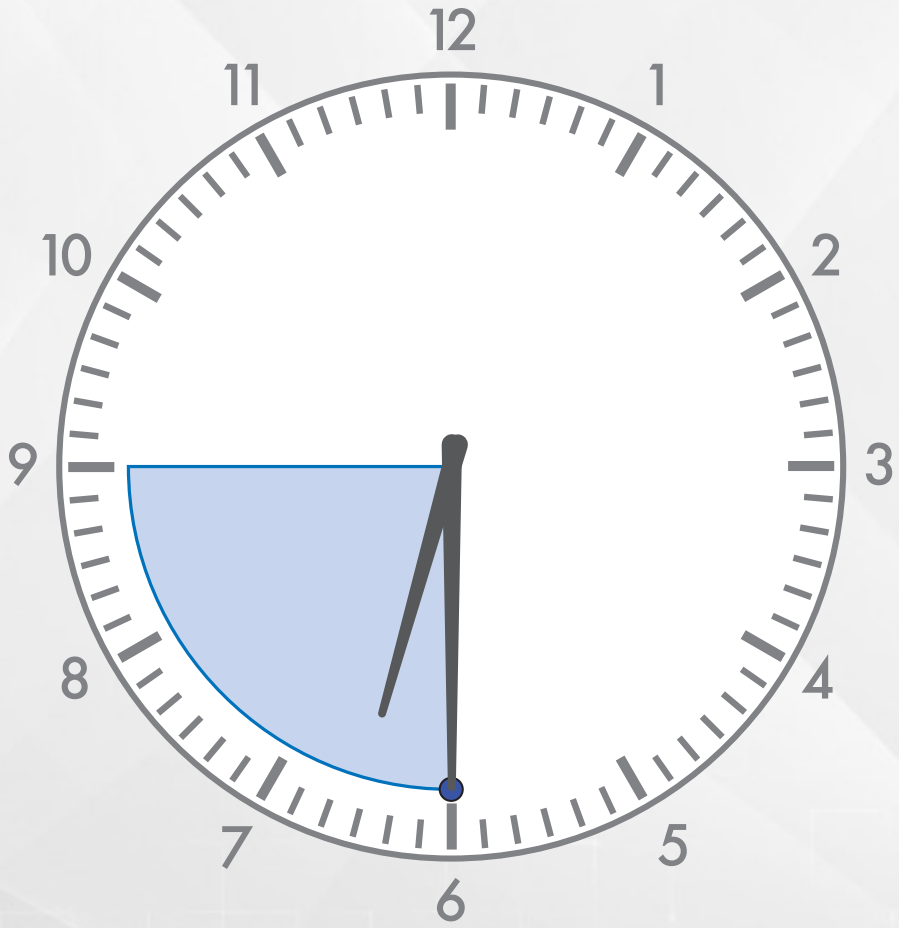

Rich Learning Task | Measurement

Passing Time

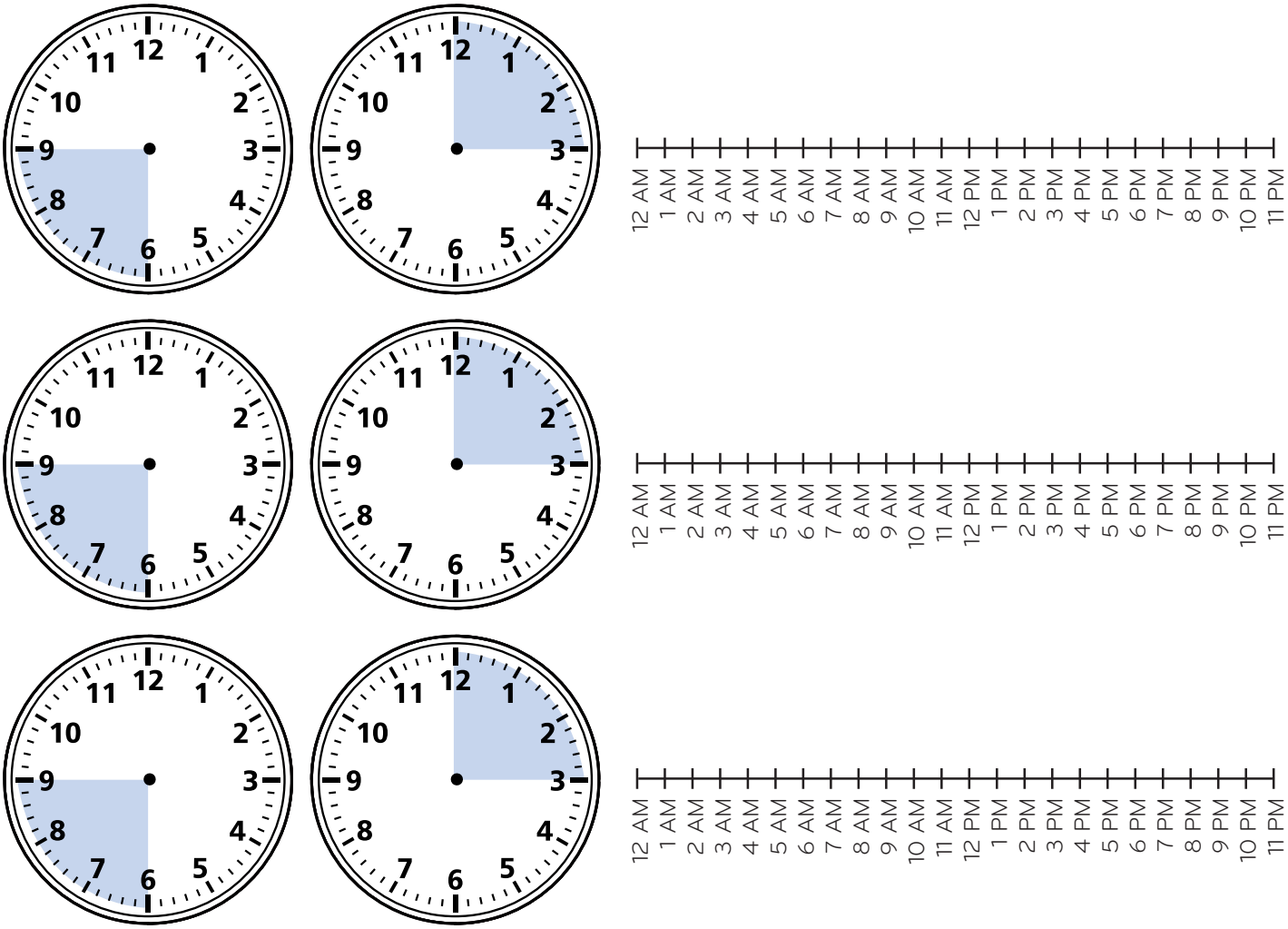

Draw hands to set the first clock to a start time where both hands are in the blue part of the clock.

Draw hands to set the second clock to an end time where both hands are in the blue part of the clock.

Calculate how much time has passed between the first time and the second time.

Repeat with at least two different times.

START END

Name _____

love learning with Mathletics

Copyright © Marian Small