One Two

Rich Learning Tasks

Dr. Marian Small

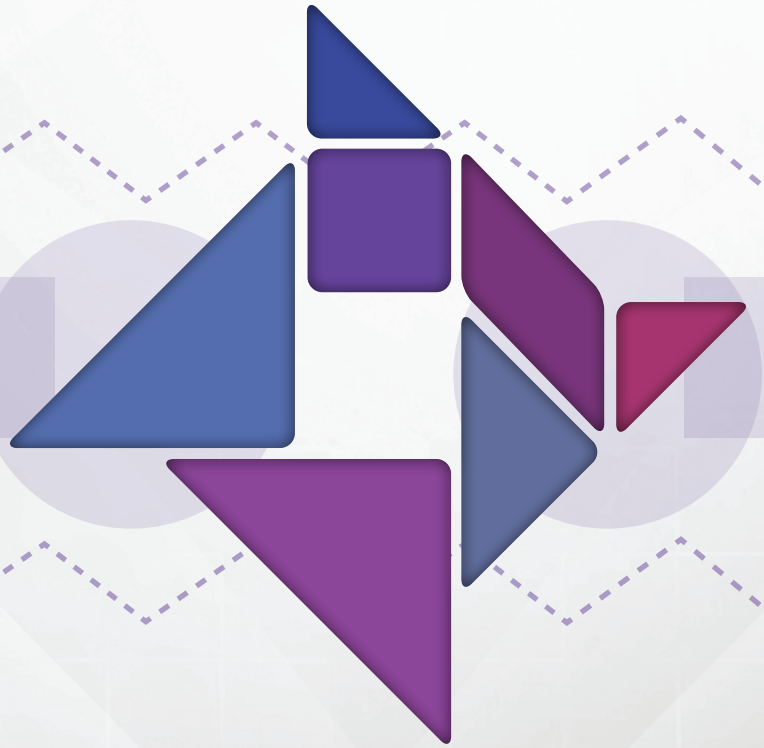

Problem Solving and Reasoning

Name:

Number

Planting Trees

Kyla can plant about 300 trees in an hour.
Mia can plant a single tree in about 13 seconds.
If they work together, how long would it take them to plant 100 trees?

Mathletics

Copyright © 3P Learning - These resources have been created in partnership with Dr. Marian Small.
For more information visit www.mathletics.com

Name:

Number

Original Numbers

30% of Number A is the same as 40% of Number B.
What could A and B be?
Think of lots of answers if you can.

Mathletics

Copyright © 3P Learning - These resources have been created in partnership with Dr. Marian Small.
For more information visit www.mathletics.com

Name:

Number

Fitting In

Look at the fraction wall.
What fraction fits into another fraction about $2\frac{1}{2}$ times?
Look for lots of possibilities.

1																			
$\frac{1}{2}$																			$\frac{1}{2}$
$\frac{1}{3}$																	$\frac{1}{3}$		$\frac{1}{3}$
$\frac{1}{4}$																$\frac{1}{4}$		$\frac{1}{4}$	$\frac{1}{4}$
$\frac{1}{5}$															$\frac{1}{5}$		$\frac{1}{5}$		$\frac{1}{5}$
$\frac{1}{6}$													$\frac{1}{6}$		$\frac{1}{6}$		$\frac{1}{6}$		$\frac{1}{6}$
$\frac{1}{8}$												$\frac{1}{8}$		$\frac{1}{8}$		$\frac{1}{8}$		$\frac{1}{8}$	$\frac{1}{8}$
$\frac{1}{9}$											$\frac{1}{9}$		$\frac{1}{9}$		$\frac{1}{9}$		$\frac{1}{9}$		$\frac{1}{9}$
$\frac{1}{10}$										$\frac{1}{10}$		$\frac{1}{10}$		$\frac{1}{10}$		$\frac{1}{10}$		$\frac{1}{10}$	$\frac{1}{10}$
$\frac{1}{12}$									$\frac{1}{12}$		$\frac{1}{12}$		$\frac{1}{12}$		$\frac{1}{12}$		$\frac{1}{12}$		$\frac{1}{12}$
$\frac{1}{15}$								$\frac{1}{15}$		$\frac{1}{15}$		$\frac{1}{15}$		$\frac{1}{15}$		$\frac{1}{15}$		$\frac{1}{15}$	$\frac{1}{15}$
$\frac{1}{18}$							$\frac{1}{18}$		$\frac{1}{18}$		$\frac{1}{18}$		$\frac{1}{18}$		$\frac{1}{18}$		$\frac{1}{18}$		$\frac{1}{18}$
$\frac{1}{20}$						$\frac{1}{20}$		$\frac{1}{20}$		$\frac{1}{20}$		$\frac{1}{20}$		$\frac{1}{20}$		$\frac{1}{20}$		$\frac{1}{20}$	$\frac{1}{20}$

Mathletics
Copyright © 3P Learning - These resources have been created in partnership with Dr. Marian Small.
For more information visit www.mathletics.com

Name:

Measurement

Combined Shape

A shape made up of 2 trapeziums and a triangle has an area of 50 cm^2. Draw the shape, label the dimensions and the area of each sub-shape and prove that the total area is 50 cm^2.

How many different possibilities can you find?

Mathletics

Copyright © 3P Learning - These resources have been created in partnership with Dr. Marian Small.
For more information visit www.mathletics.com

Name:

Measurement

Wrapping a Cuboid

The surface area of a cuboid is close to 75 cm^2.
What could the length, width, and height be?

Mathletics

Copyright © 3P Learning - These resources have been created in partnership with Dr. Marian Small.
For more information visit www.mathletics.com

Name:

Measurement

Predicting Area

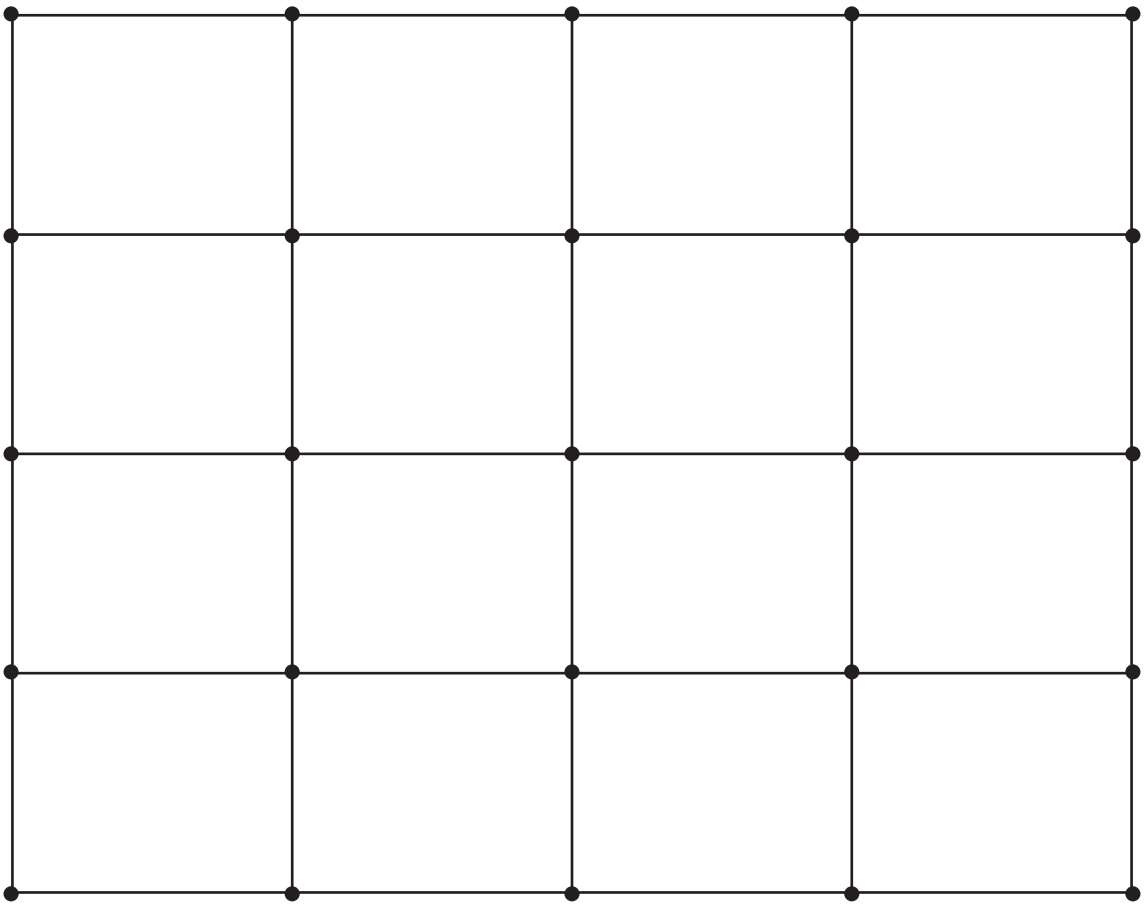

Make as many shapes as you can on the board where the vertices are positioned on the pegs, and so there is exactly one peg inside the shape.

How can you predict the area of the shape by knowing how many pegs are on its outside?

Mathletics

Copyright © 3P Learning - These resources have been created in partnership with Dr. Marian Small.
For more information visit www.mathletics.com

Equal for 10

$2x + 3$ is worth the same as another algebraic expression when $x = 10$ but not for other values of x.

What could the other expression be?

Are there other possibilities?

How could you use models to show that this is true?

Mathletics

Copyright © 3P Learning - These resources have been created in partnership with Dr. Marian Small.
For more information visit www.mathletics.com

Name:

Building a Mean

One way to work out the mean (average) of a set of data is to use cubes to represent the data and move the cubes around to make the data equal. The mean is the length of the equal pieces of data.

For example, the mean (average) of 7, 10, and 16 is 11 because:

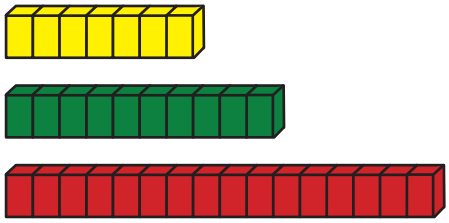

It turns into what you see below when you rearrange the cubes.

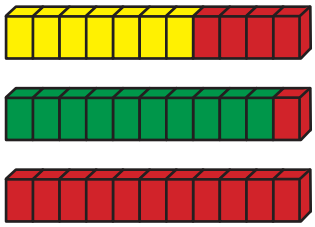

Your task is to find 6 numbers where the mean increases 4 of them but decreases 1 of them.

Use cubes to represent the data.

Try to find lots of possibilities.

Mathletics

Copyright © 3P Learning - These resources have been created in partnership with Dr. Marian Small.
For more information visit www.mathletics.com